4

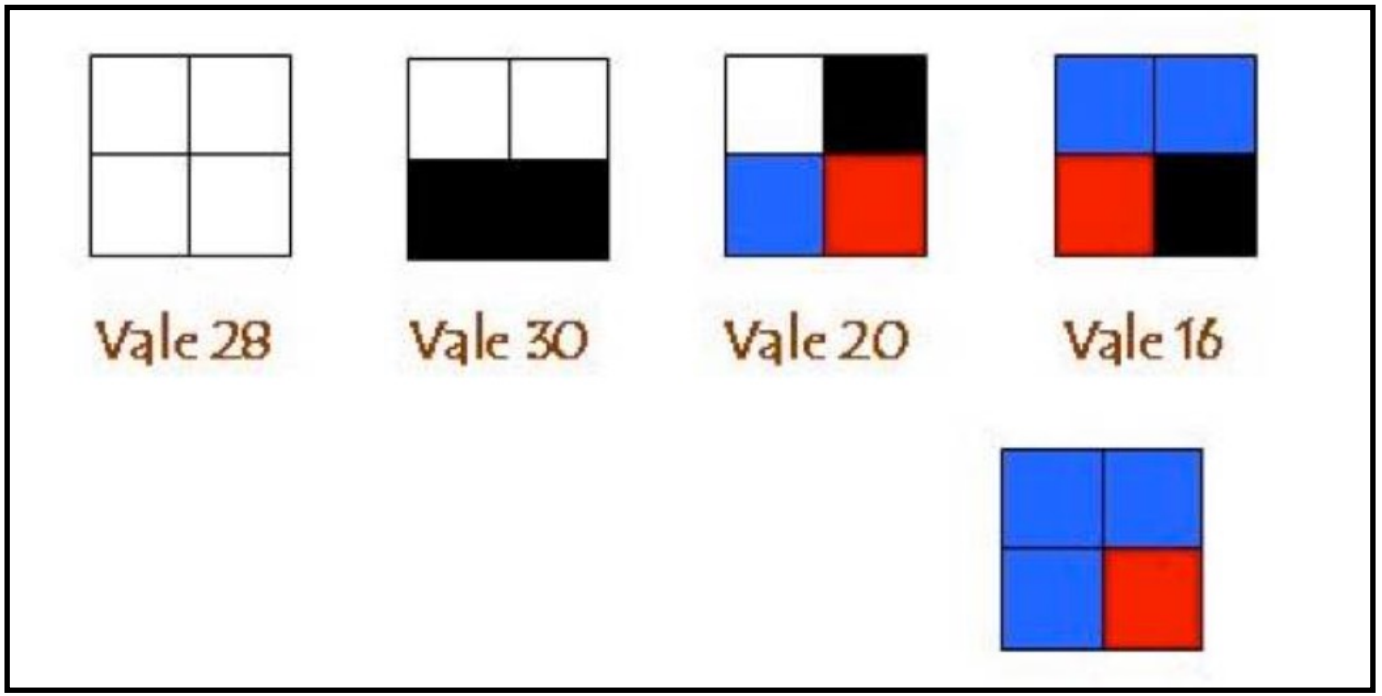

Quin és el valor de la última figura?

BONUS

El pare de María té 5 filles: Lala, Lele, Lili, Lolo... Quina és la 5a filla?